ESCALAS, TONOS Y SEMITONOS CURSO 1º

Nombre:

1.

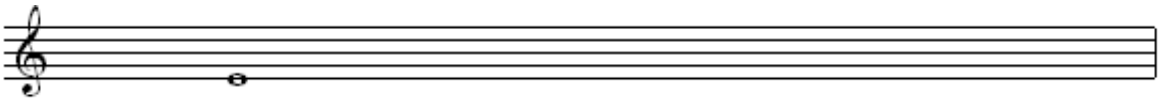

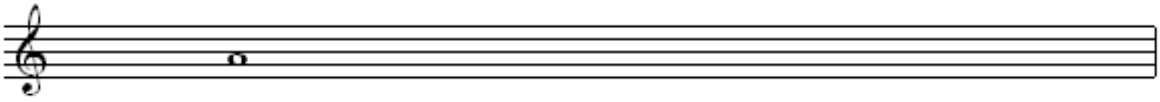

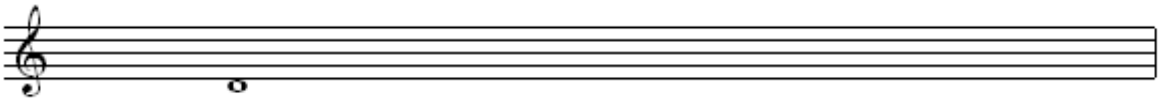

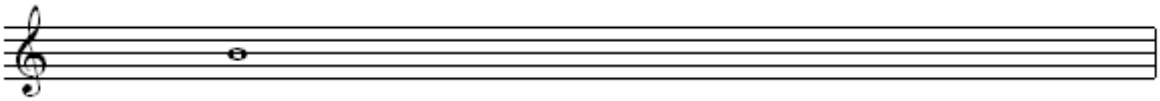

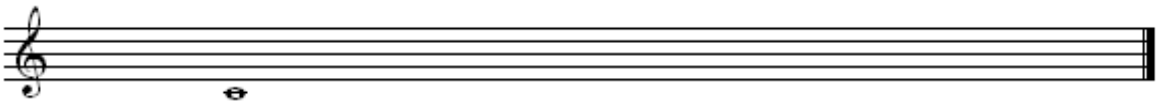

Escribe las siguientes escalas ascendentes y descendentes:

2.

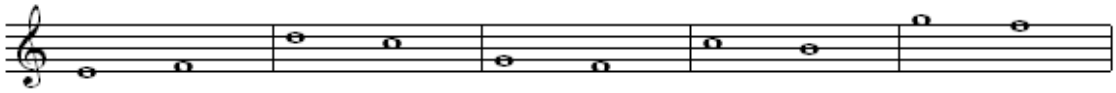

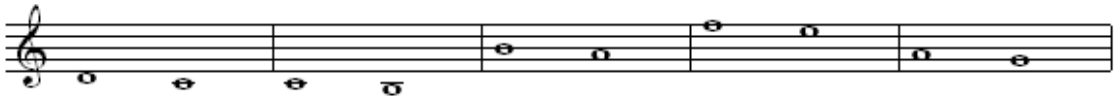

Clasifica en tonos y semitonos: